Ms. Brooks

Summer Packet

How To Read Notes

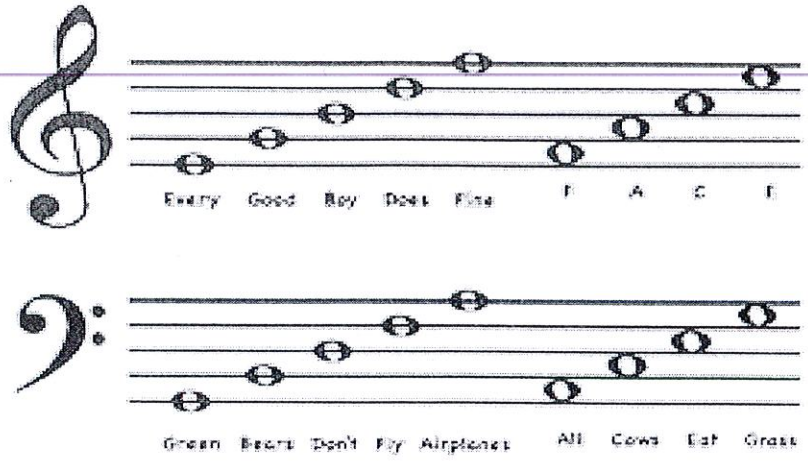

Please make your own sentences with these letters:

FACE

_____

EGBDF

_____

ACEG

_____

GBDFA

_____

In the next box, find the name of each note and then write the note as many times as you can, in the box next to the name. choices: (whole note, half note, quarter note, eighth note, pair of eighth notes)

Drawing Notes

Name each note and copy it into your books 10 times. Be sure to make the stem go the correct side!

Name each note. Write as many times as possible.

Note	Name	Copy 10 Times!
𝅝		
𝅗𝅥		
𝅘𝅥		
𝅘𝅥𝅮		
𝅘𝅥𝅯		
𝅘𝅥𝅰		
𝅘𝅥𝅱		
𝅘𝅥𝅲		

use this for the next page.

Rhythm Pyramid
Notes

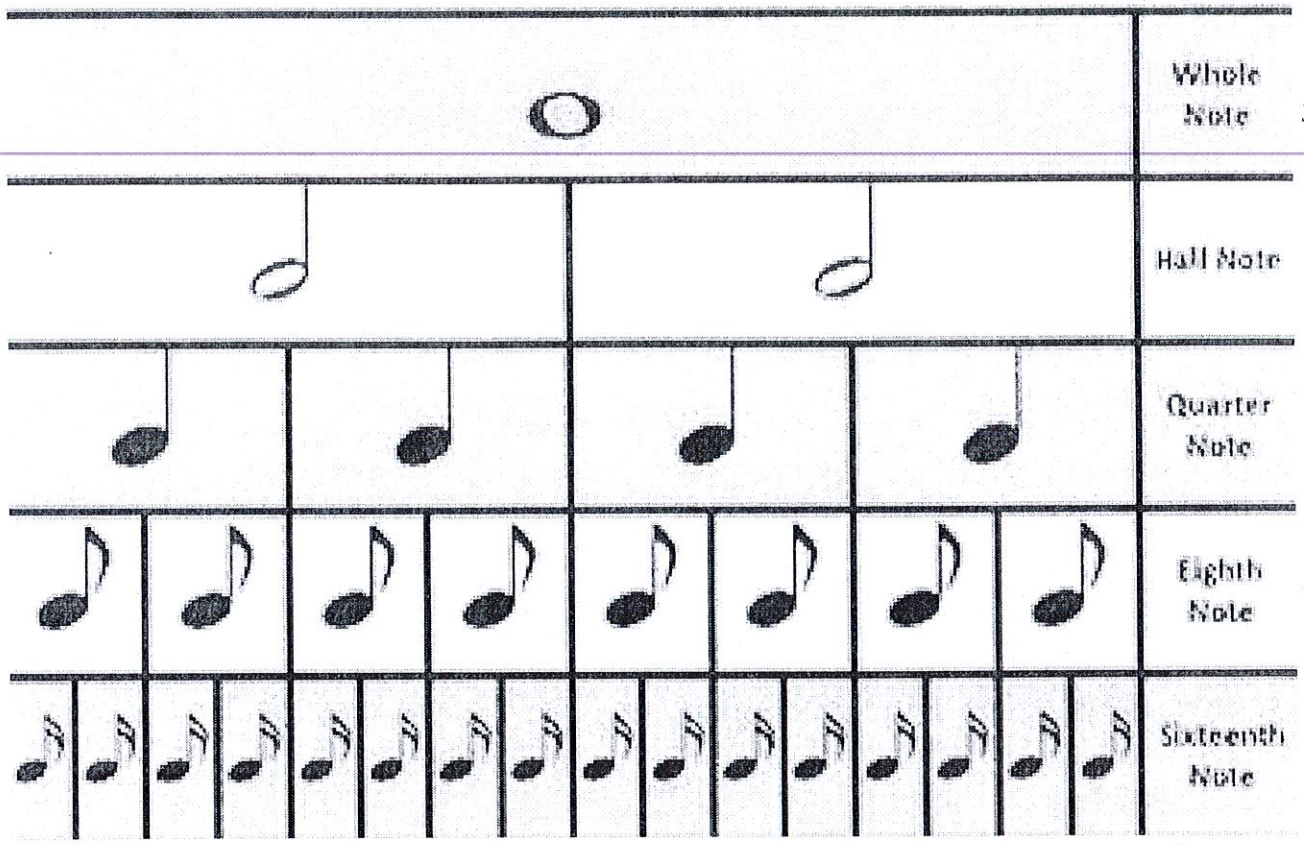

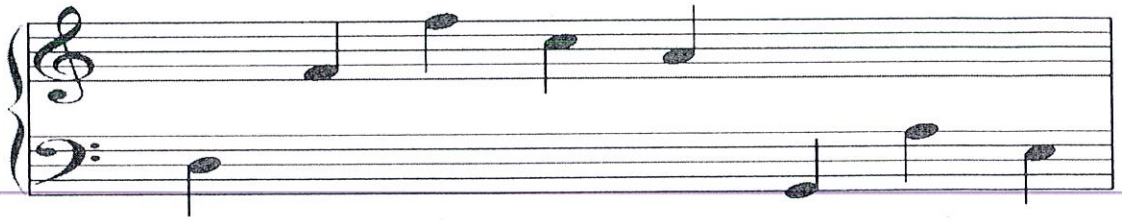

Name the note:

1.

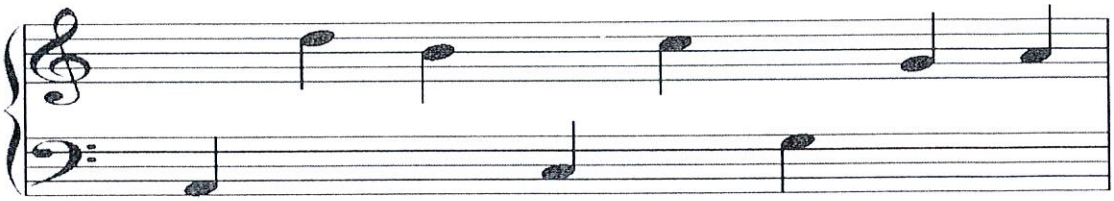

☐ ☐ ☐ ☐ ☐ ☐ ☐ ☐

2.

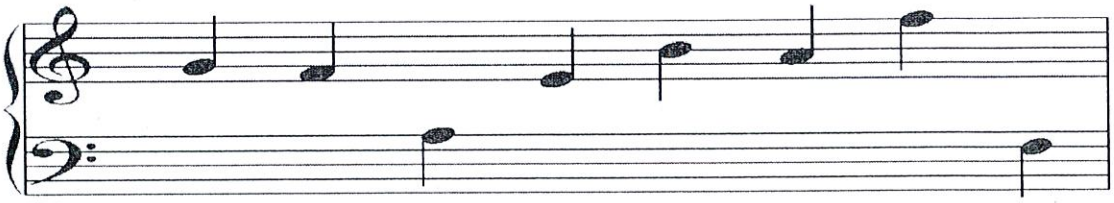

☐ ☐ ☐ ☐ ☐ ☐ ☐ ☐

3. ☐ ☐ ☐ ☐ ☐ ☐ ☐ ☐

Completed On:_____ Number Correct:_____ / 24

Copyright © 2012 Top Clef Publishing
SAMPLE ONLY — COPYRIGHTED MATERIAL

Music Subtraction! 1

Given the number of beats next to the rhythms, then subtract.

WRITE THE NUMBER OF BEATS NEXT TO THE RHYTHMS, THEN SUBTRACT.

1. 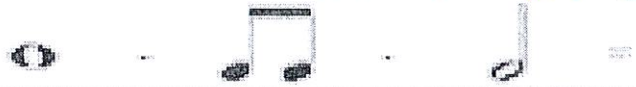 = _____

2. 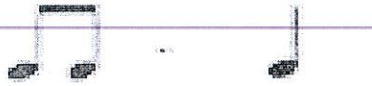 = _____

3. 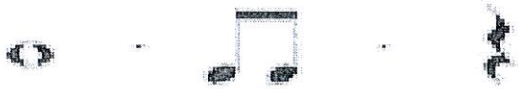 = _____

4. 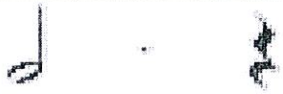 = _____

5. 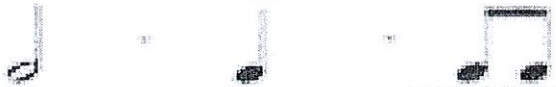 = _____

6. 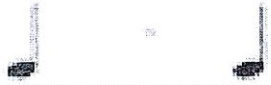 = _____

7. 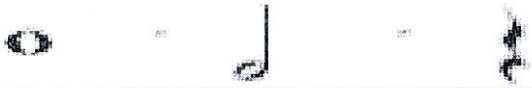 = _____

8. 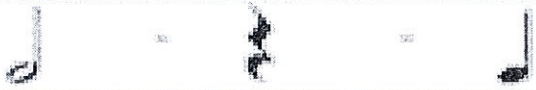 = _____

9. 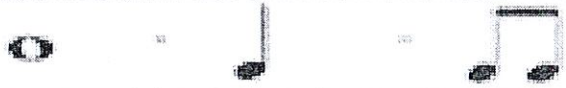 = _____

10. 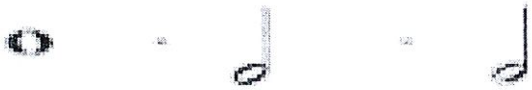 = _____